NAME _____ DATE _____

PLACE VALUE OF THE DIGITS

Write base ten, three digit numbers in unit form. Show the value of each digit.

1) What is the value of the 2 in 425?

H	T	O

= _____ (OR) ____

2) What is the value of the 3 in 359?

H	T	O

= _____ (OR) _____

3) What is the value of the 9 in 429?

H	T	O

= _____ (OR) ___

4) What is the value of the 5 in 951?

H	T	O

= _____ (OR) ___

5) What is the value of the 7 in 789?

H	T	O

= _____ (OR) _____

6) What is the value of the 4 in 647?

H	T	O

= _____ (OR) ____

edubuzzkids.com © 2015. All Rights Reserved.